Die Zahl 7

1.Finde die Plusaufgaben !

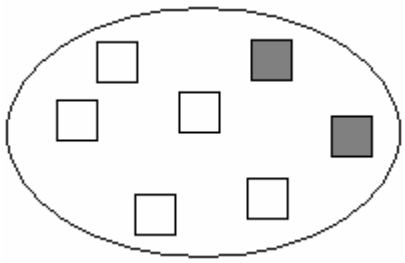

7 = ____ + ____

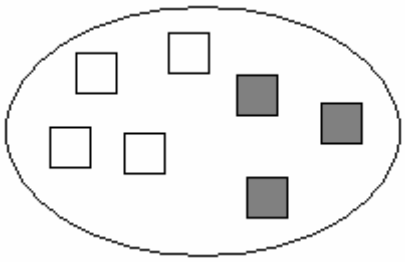

7 = ____ + ____

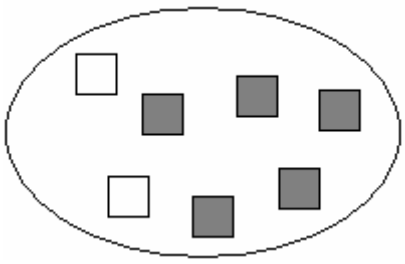

7 = ____ + ____

Arbeitsblaetter.NET | Weitere Arbeitsblätter und Montessori Material gibt´s bei www.Montessori-Lernwelten.de