Zähle jeweils die Formen.
Umkreise das jeweils richtige Zahlwort.

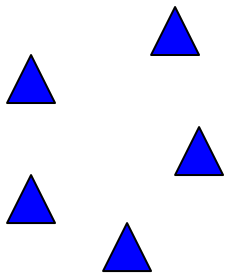	vier sieben fünf
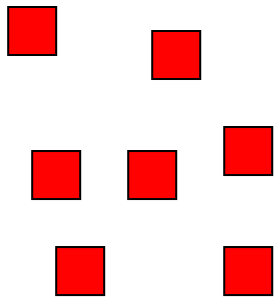	sieben neun acht
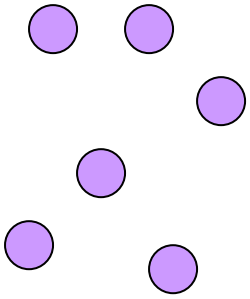	drei eins sechs
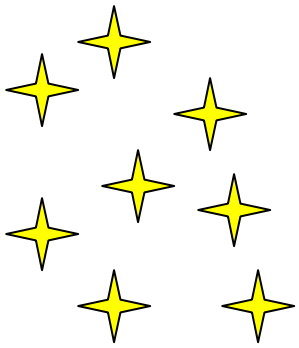	elf acht neun
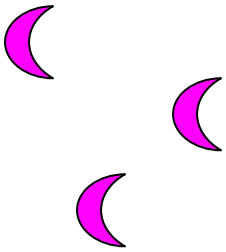	zwei fünf drei
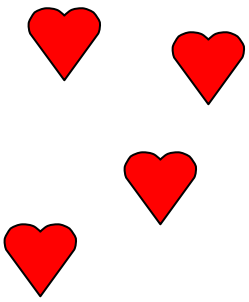	acht vier sieben
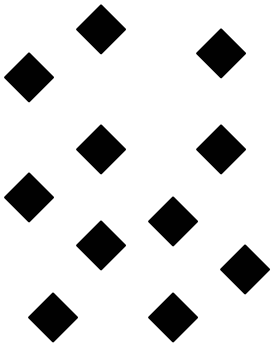	zehn zwölf elf
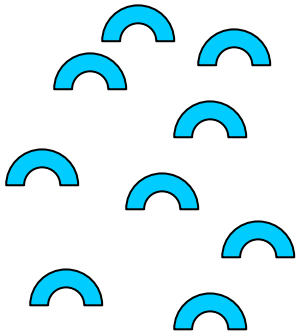	sieben neun acht